Worksheet 45 · Count coins — under $1

Add up the money. Type your answer in cents.

#1

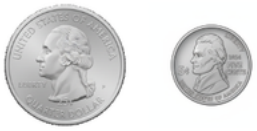

What is the total value?

_____ cents

#2

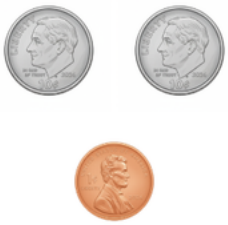

What is the total value?

_____ cents

#3

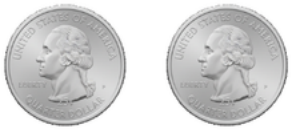

What is the total value?

_____ cents

#4

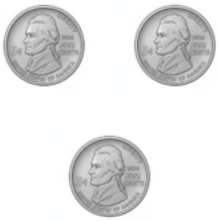

What is the total value?

_____ cents

#5

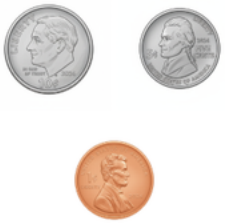

What is the total value?

_____ cents

#6

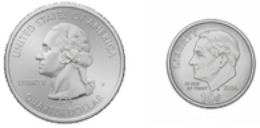

What is the total value?

_____ cents

#7

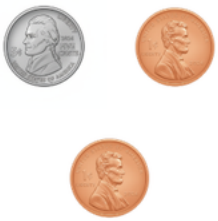

What is the total value?

_____ cents

#8

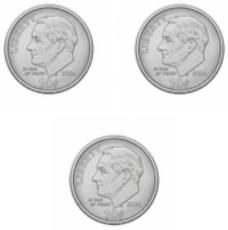

What is the total value?

_____ cents

#9

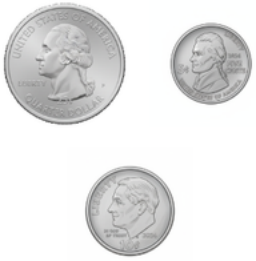

What is the total value?

_____ cents

#10

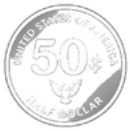

What is the total value?

_____ cents

#11

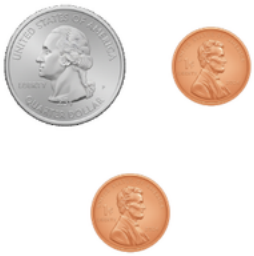

What is the total value?

_____ cents

#12

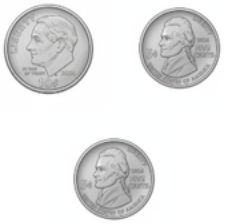

What is the total value?

_____ cents

www.k5genie.com

© k5 Genie · For personal & classroom use